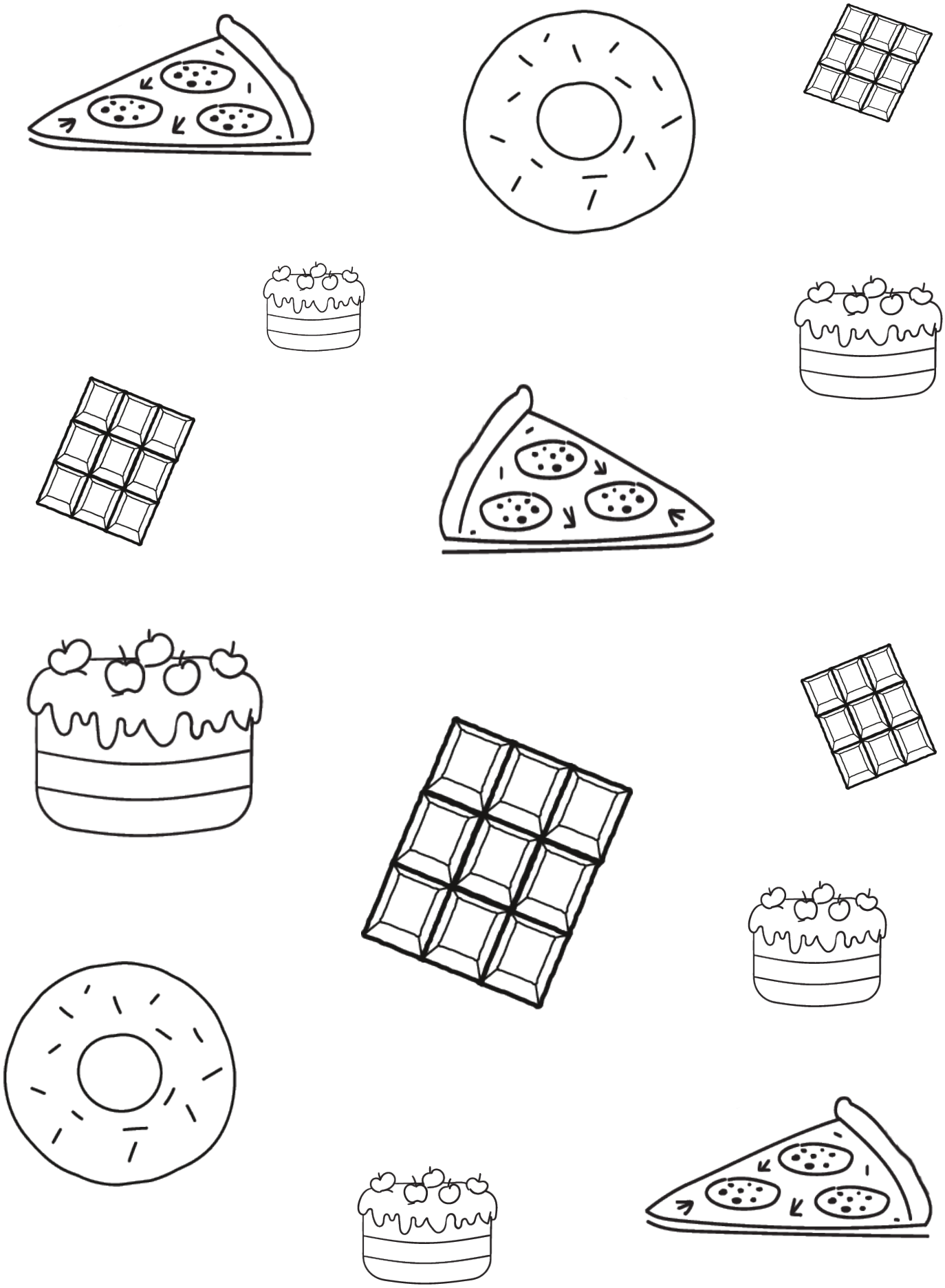

Сложность ☆

banda_umnikov
banda_u

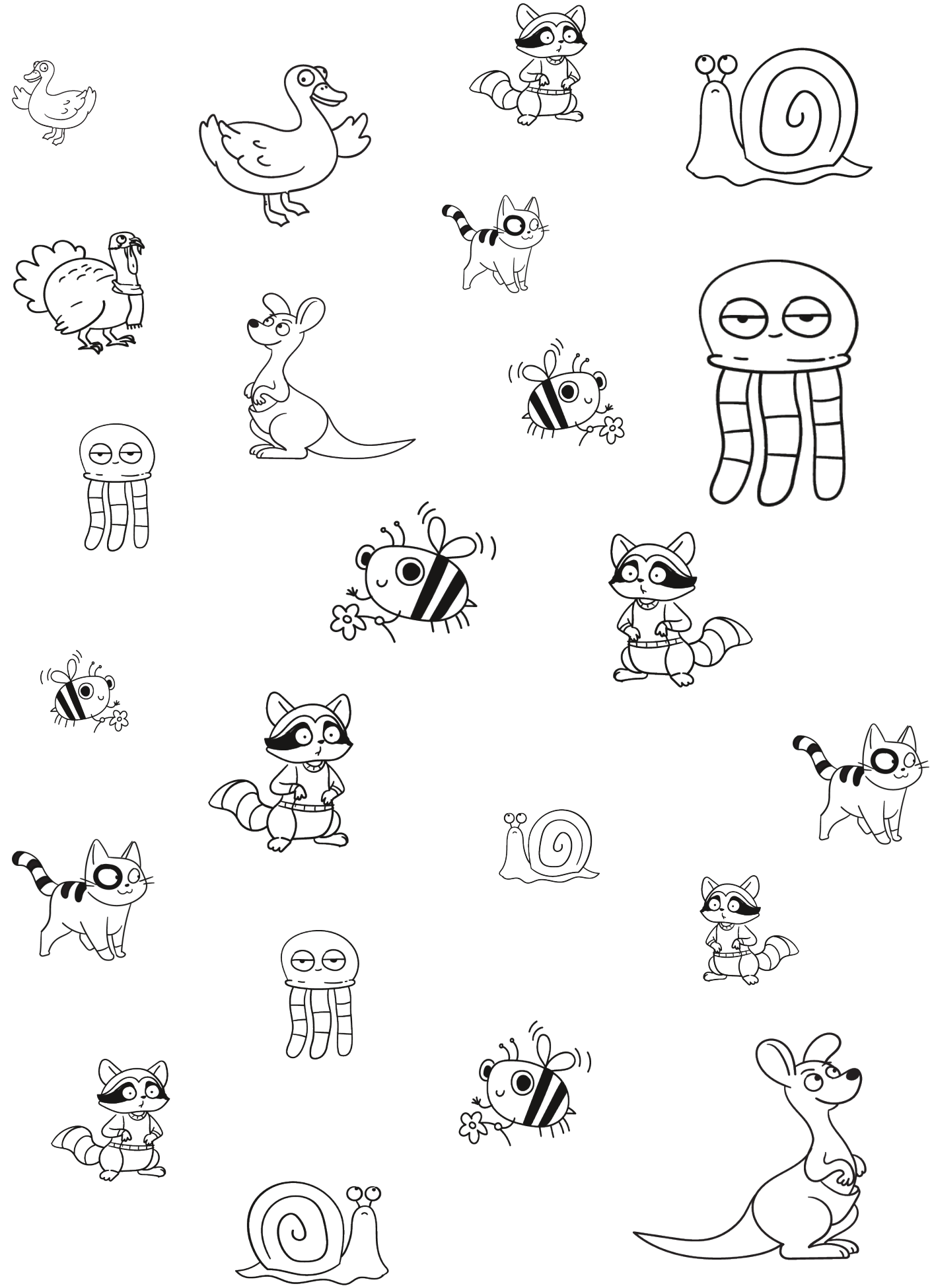

Сложность ☆☆

banda_umnikov
banda_u

Сложность ☆

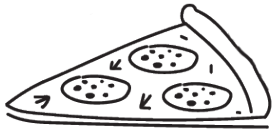

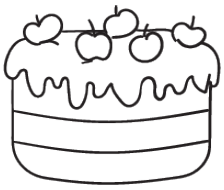

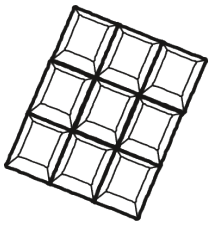

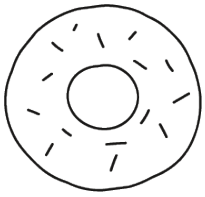

Подсчитай все предметы и запиши их количество в ячейки.

Сложность ☆☆

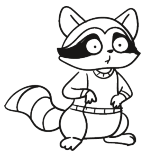

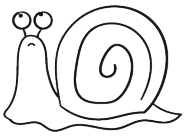

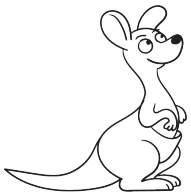

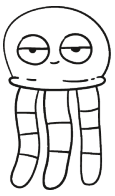

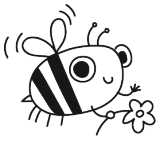

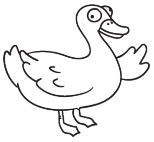

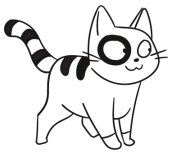

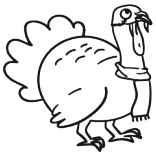

Подсчитай всех животных и запиши их количество в ячейки.

banda_umnikov
banda_u